Blå og hvit

Nedenfor ser du fire like store kvadrater, alle har sidelengde lik 1.
Alle inneholder blå sirkler som berører hverandre, men ikke overlapper hverandre.

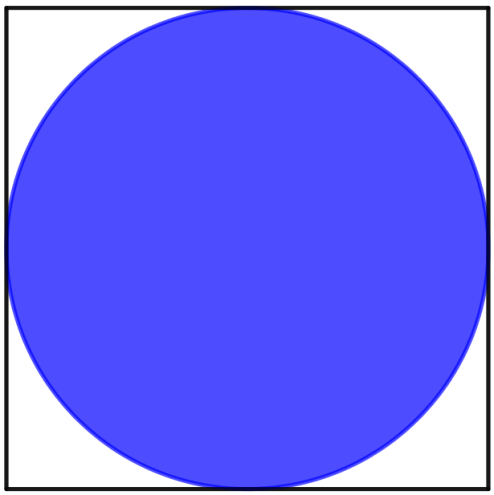

Figur 1

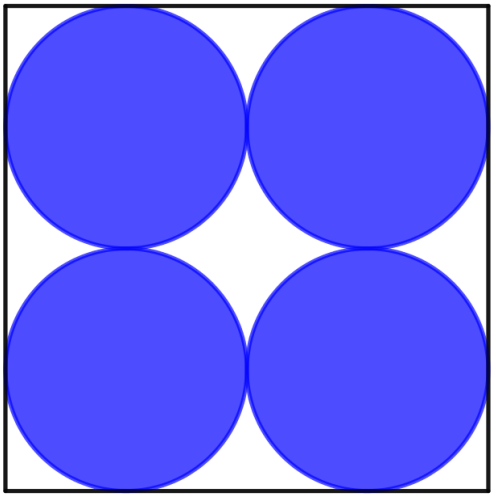

Figur 2

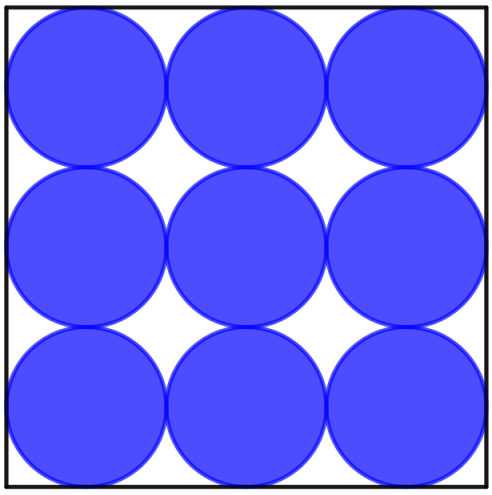

Figur 3

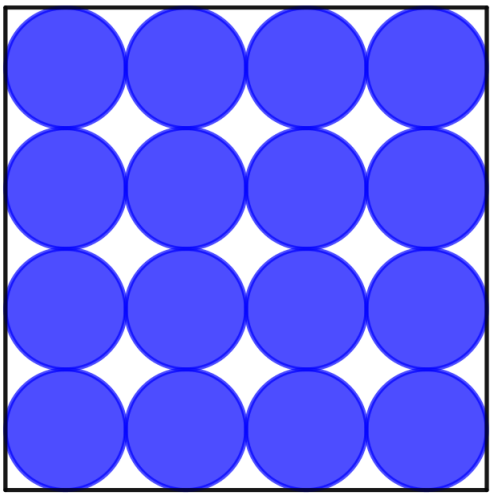

Figur 4

I hvilken av de fire figurene er det blå arealet størst?